PRIMARY THREE – ENGLISH SCIENCE

2019-2020 ACADEMIC YEAR

Date: Friday, 10th April, 2020

Unit 5 – ELECTRICITY – ANSWER KEY

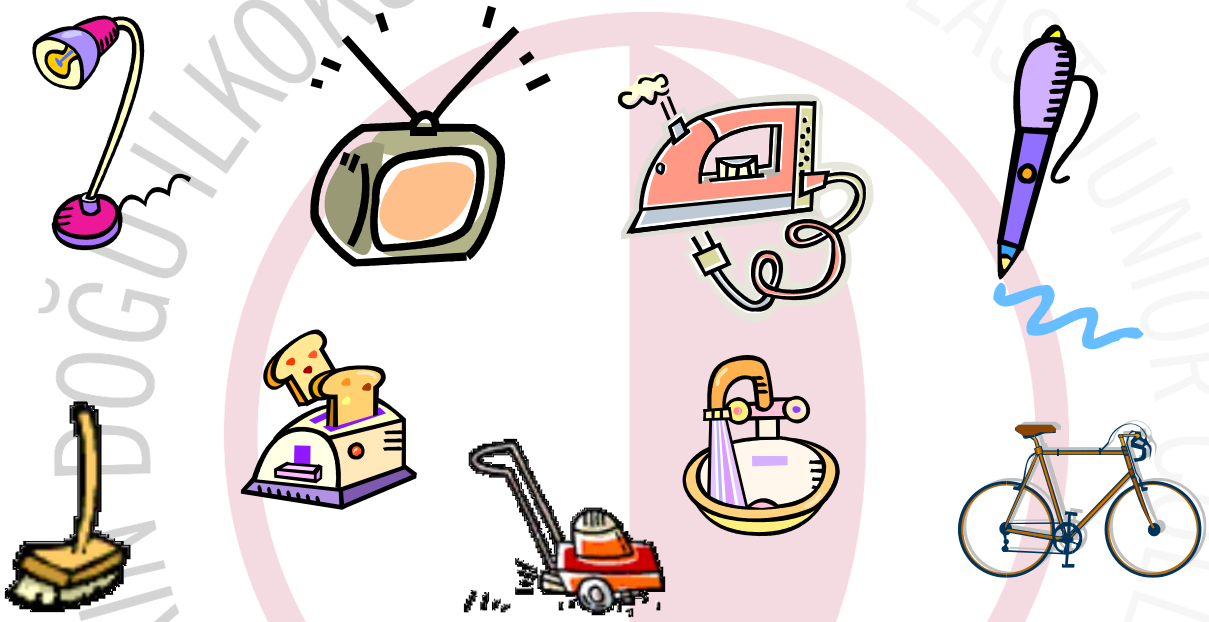

A.Please put the pictures in the correct box.

Uses electricity	Doesn't use electricity
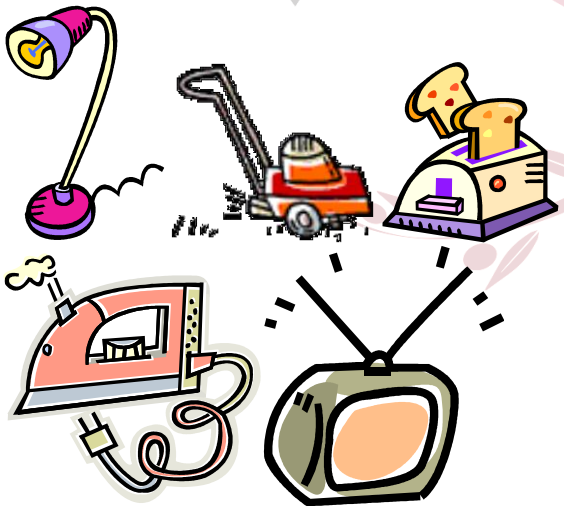	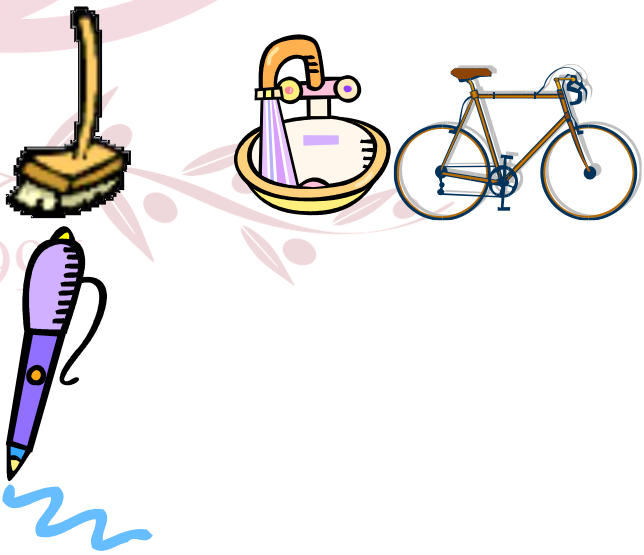

B. Match the words with the pictures.

1) 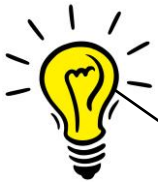

2) 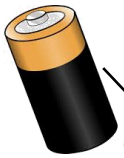

3) 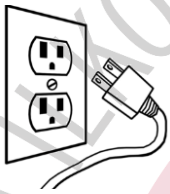

4) 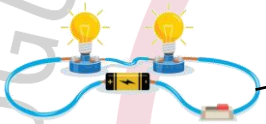

5) 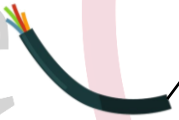

sockets

wire

bulb

circuit

battery

C. Use the symbols in the box and complete the circuits.

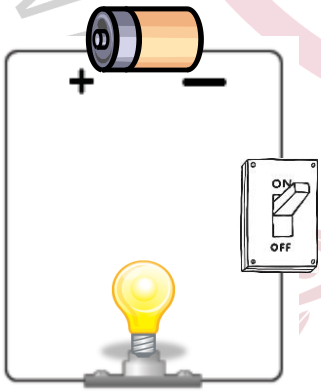

The switch is ON

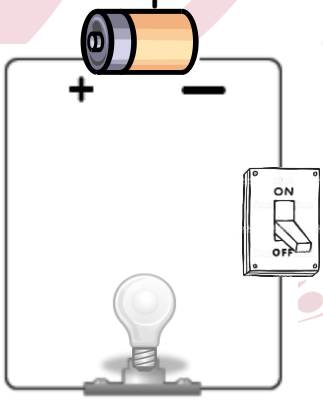

The switch is OFF

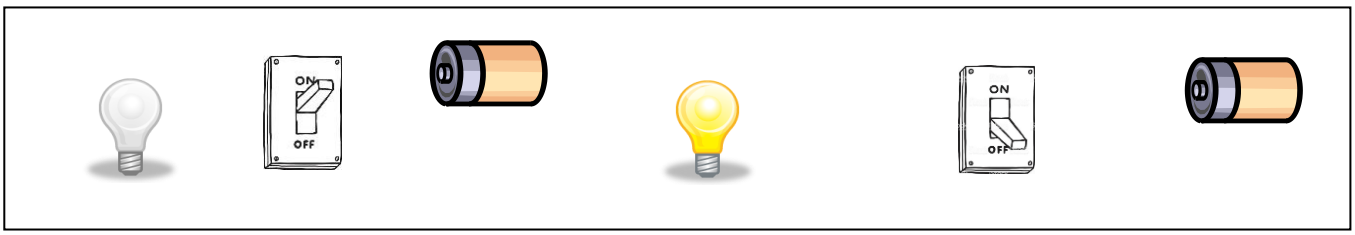